Name of Candidate	
Index Number	
School	

Mauritius Examinations Syndicate

Prevocational Examination

Specimen Paper Year IV

NUMERACY & PROBLEM SOLVING SKILLS
UNDERSTANDING NATURE

DURATION: 1 HOUR

Instructions

1. Write your Name, Index Number and School Name in the space provided above.
2. You should not use red ink in answering questions.
3. Write all your answers clearly on the question paper.
4. Attempt all questions.

Section/ Question	Marking		Revision		Quality Control	
	Marks	Sig.	Marks	Sig.	Marks	Sig.
Qu 1						
Qu 2						
Qu 3						
Qu 4						
Qu 5						
Qu 6						
Total						

Question1 (10 marks)

Circle the correct answer.

a) In 1994, Hollanda greatly affected Mauritius? It……. .

A caused death due to hunger.

B caused severe drought.

C destroyed houses and fields.

D caused death due to intense cold.

b) Which one of the following describes intense rainfall for more than 24 hours?

A Gusts B Flash Floods

C Torrential rainfall D Global Warming

c) In which one of the following does the Earth tremble for a few seconds?

A Tsunami B Earthquake

C Volcanoes D Landslide

d) Waste plastic products can be converted into new products. What is the name of this process?

A Reduction B Recycling

C Recondition D Reconstruction

e) We can make ……..from organic materials such as leaves.

A compost B soil

C clay D pesticides

f) Which one of the following is an example of a green waste?

A Glass B Iron nails

C Dry cells D Branches

g) Which one of the following hazards can cause food poisoning?

A Spreading of microbes by rats in a market

B Placing many plugs in the same socket

C Leaving objects lying on the floor

D Piling books high on a shelf

h) Which one of the following shows the correct order of the 3Rs principle?

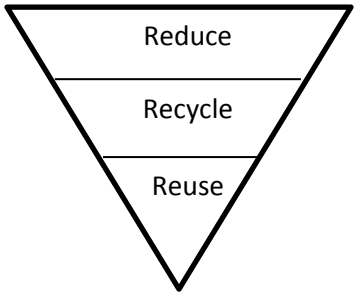

A

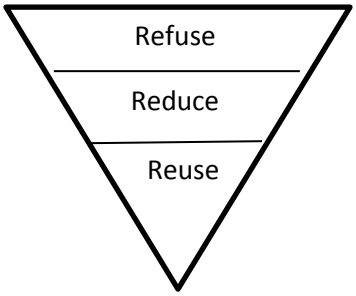

B

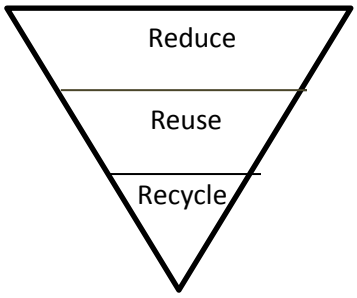

C

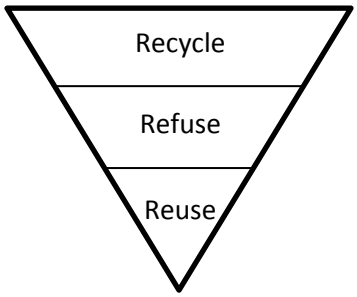

D

i) Which one of the following materials is a **non conductor** of electricity?

A Copper C Iron

B Aluminium D Plastic

j) Which one of the following signs shows a risk of electric shock?

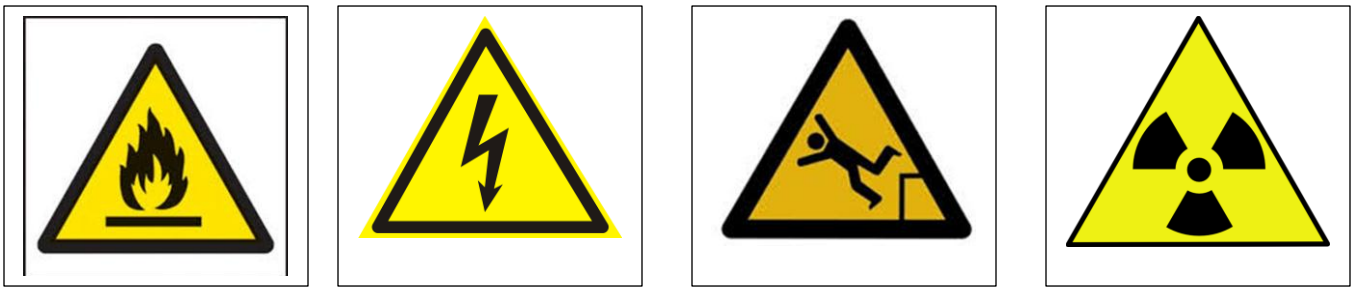

A B C D

Question 2 (8 marks)

a)

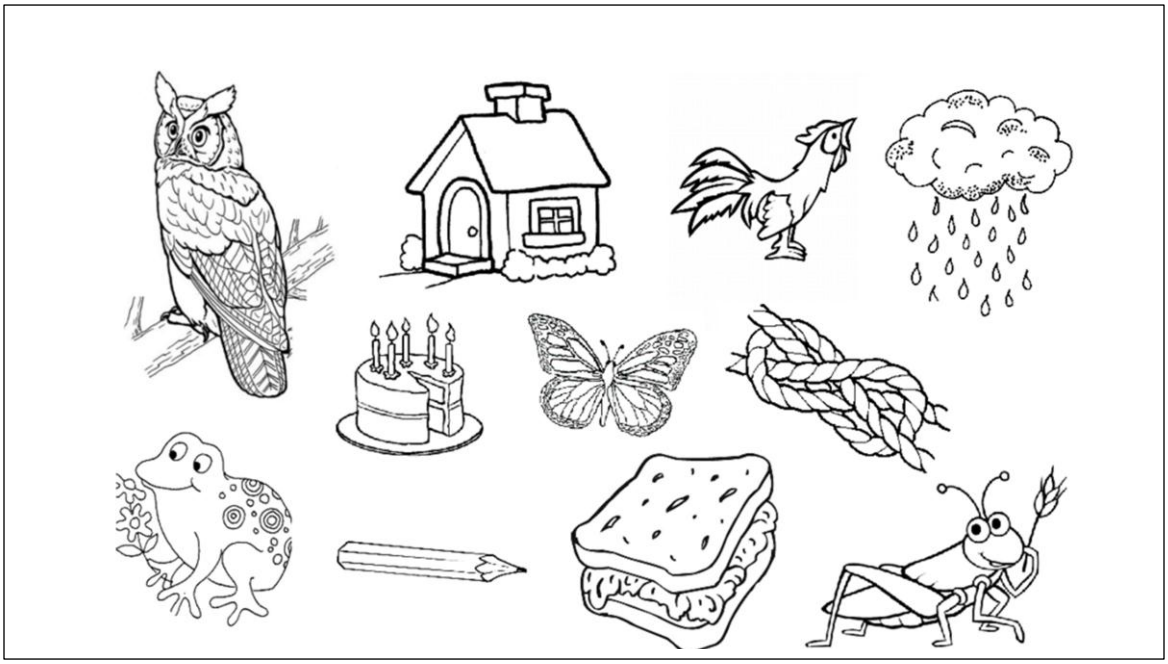

Diagram 1: Living and non living things

Study the picture in **diagram 1** and identify 3 living and 3 non living things

3 living things	3 non living things

b) One characteristic of living things is reproduction. Give **two** other characteristics of living things.

I. ……

II. ……

Question 3 (8 marks)

a) Match **Column A**, showing some hazards, with the corresponding precautions that can be taken to avoid them from **Column B**.

Column A
Electrocution
Suffocation
Poisoning
Falling
Burning

Column B
Keep the floor free from soaps or detergents.
Be careful when using matches.
Repair all damaged electric wires.
Close all cooking gas tightly.
Keep food well covered and refrigerated.

b)

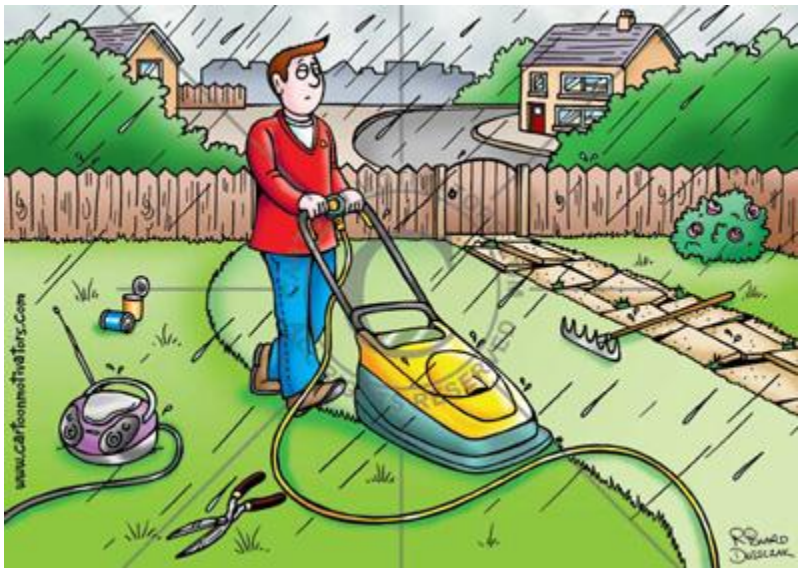

Diagram 2: Man mowing the lawn under heavy rainfall

Question 4 (8 marks)

Study **diagram 2** below. Circle **three** hazards which can be seen in this picture.

a)

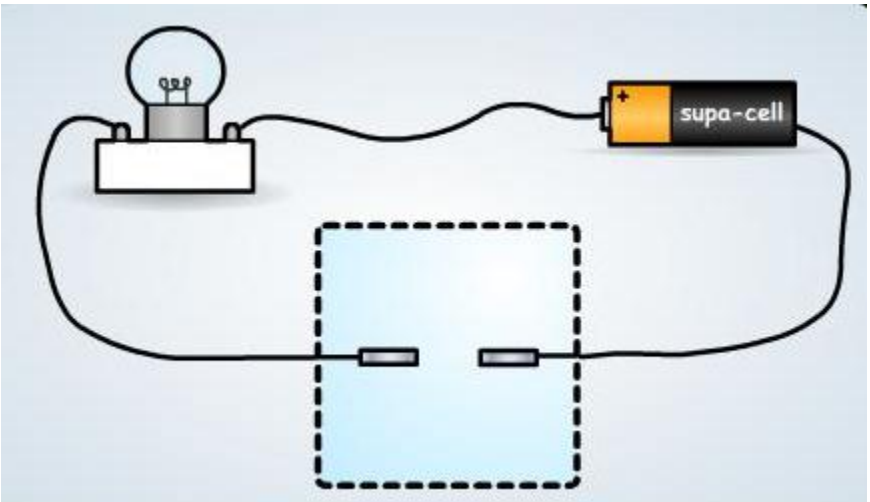

Diagram 3: Incomplete electric circuit

Diagram 3 shows an incomplete electric circuit.

Below is a list of objects.

Circle two objects which, when inserted in the circuit, will cause the bulb to light up.

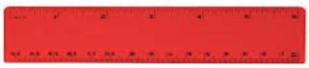

Plastic Ruler

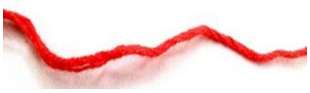

Piece of woolen thread

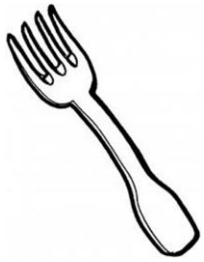

Steel fork

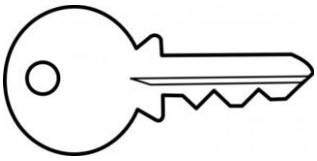

Iron key

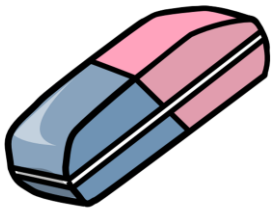

Eraser

b)

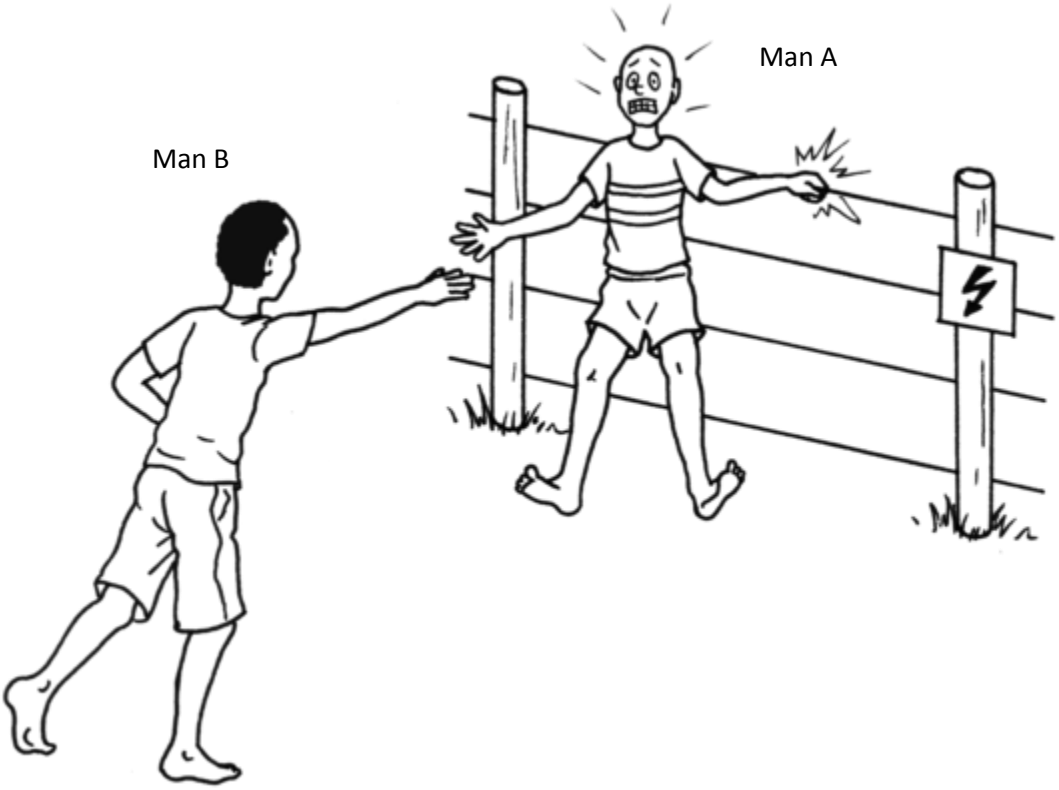

Diagram 4: Man A getting an electric shock

Study **diagram 4** below which shows man A getting an electric shock on an electrified fencing. Man B is rushing to help him.

I. In the diagram, Man B is giving his hand to Man A to help him. Why is this dangerous for Man B?

……

II. Give two precautions that Man B must take while helping Man A.

1. ……

……

2. ……

……

Question 5

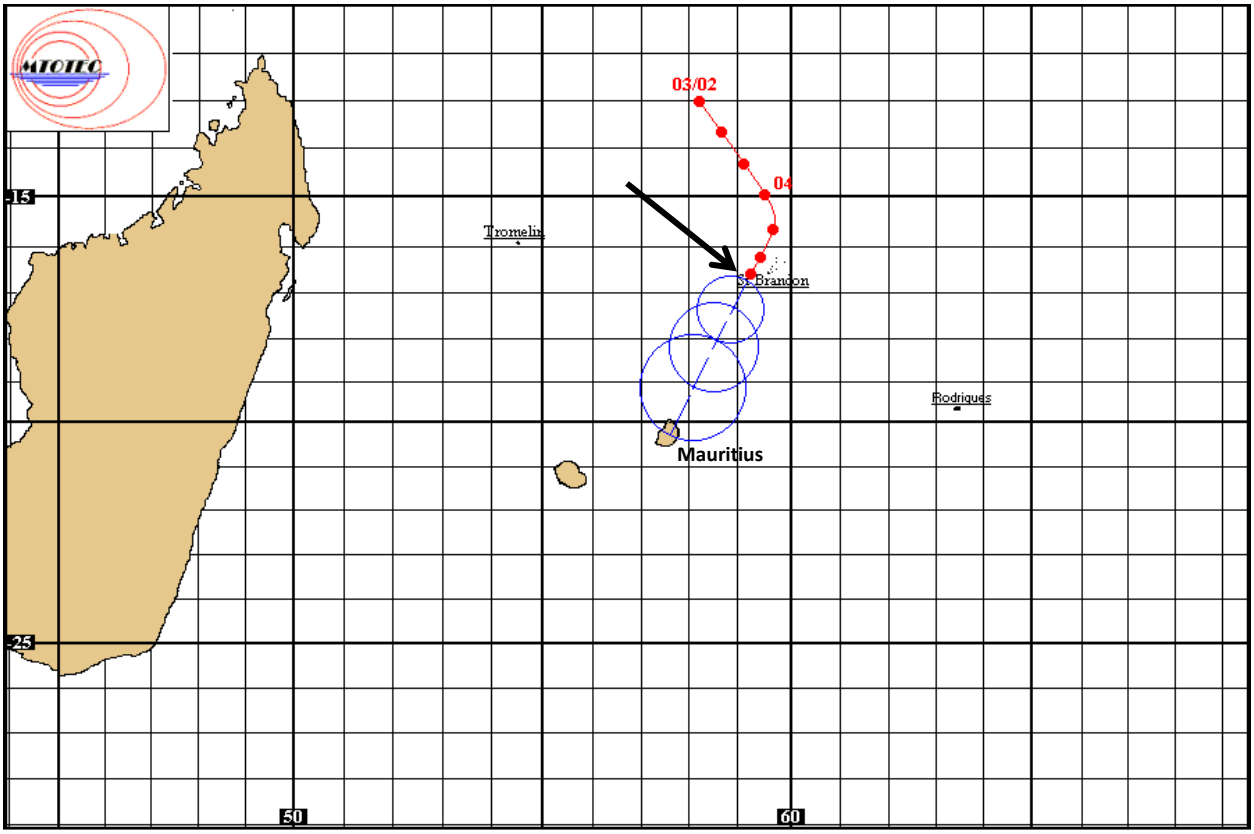

Diagram 5: Cyclone trajectory

(9 marks)

Study **diagram 5** which shows the trajectory of a cyclone. At 05 00 am on the 22nd February, the cyclone is at the point indicated by the arrow. It is moving at a speed of 15 km/hr. Mauritius is expected to register winds of 120km/hr or more in the next 12 hours.

a) In which season are cyclones more commonly formed in the Indian Ocean?

……..

b) In which direction is the cyclone moving?

……..

c) Why is Madagascar affected by cyclones more often than Mauritius or Rodrigues?

……..

……..

d) The Meteorological Services issued a class 2 warning when the cyclone was in the position shown by the arrow in the diagram. Explain why.

……..

……..

e) Name another natural calamity which affects your country regularly.

……..

f) What harm does the natural calamity you named in part (d) cause to your country?

……..

……..

Question 6

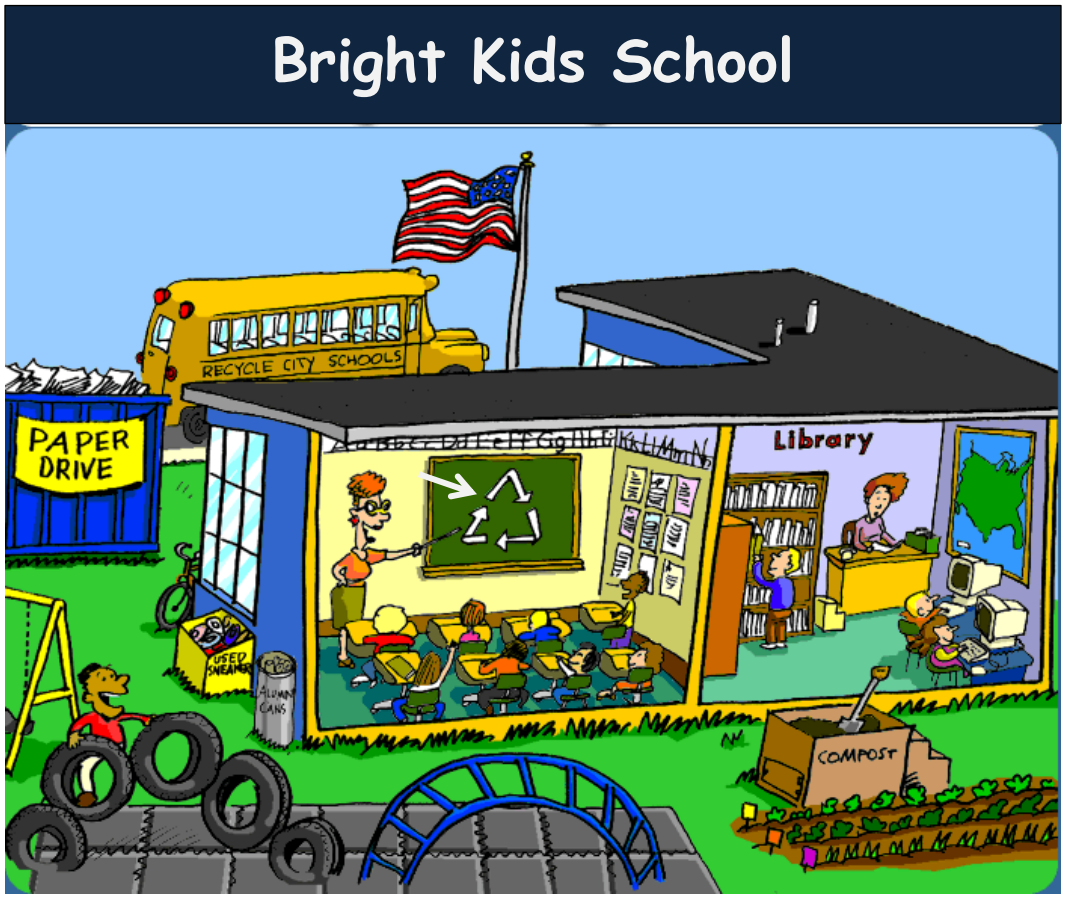

Diagram 6: Bright Kids School

(7 marks)

Study **Diagram 6** below. The school wants to protect the environment and is reusing and recycling many products.

a) What does the sign drawn on the teacher's board (shown by the arrow) represent?

……

b) Give two examples from the diagram where the school is either recycling or reusing waste.

I. ……

……

II. ……

……

c) When we consume a lot we create more waste. Why is creating more waste bad for the environment?

……

……